Telling the Time

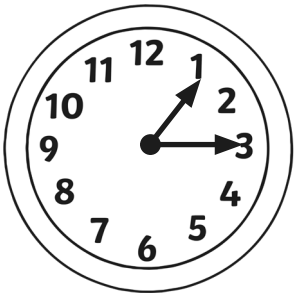

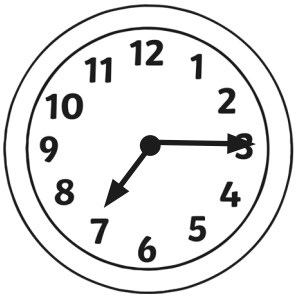

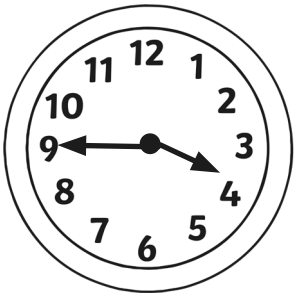

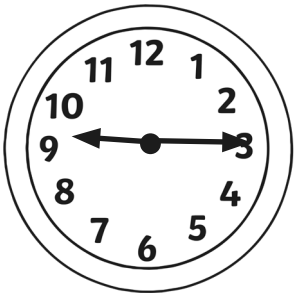

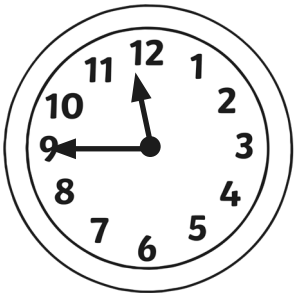

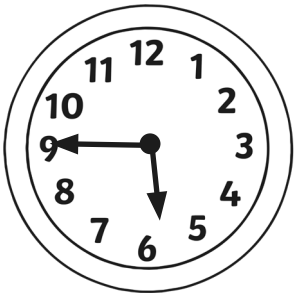

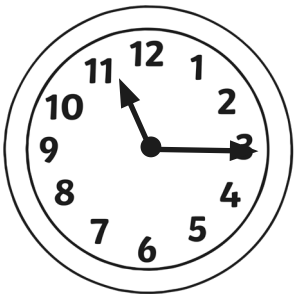

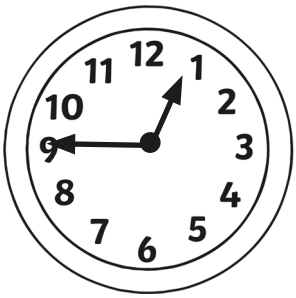

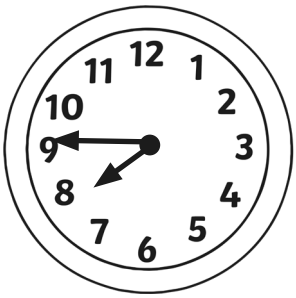

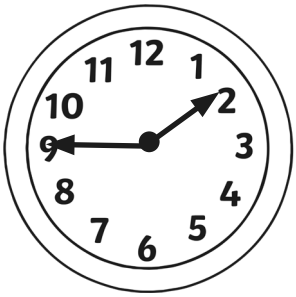

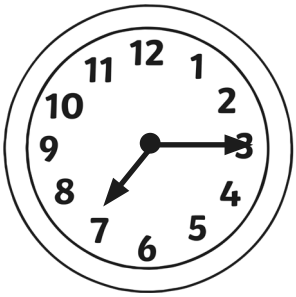

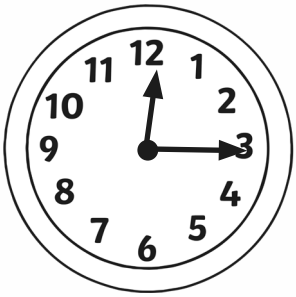

Write down the time each clock is showing on the line underneath.

Telling the Time **Answers**

Write down the time each clock is showing on the line underneath.

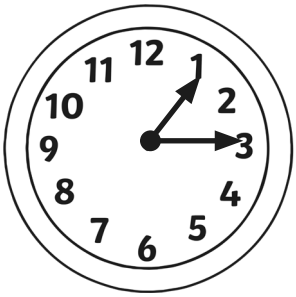 **quarter past one**	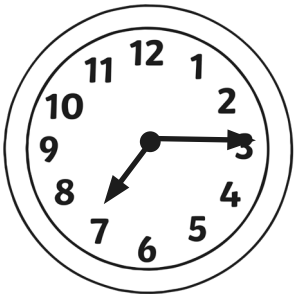 **quarter past seven**	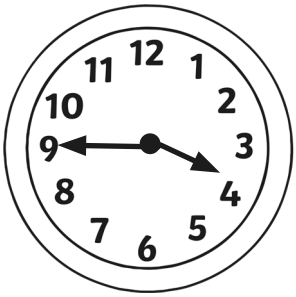 **quarter to four**
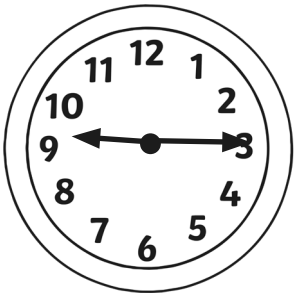 **quarter past nine**	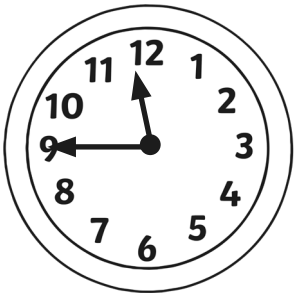 **quarter to twelve**	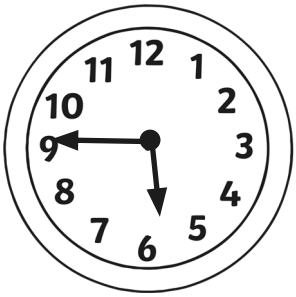 **quarter to six**
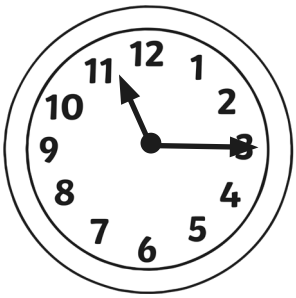 **quarter past eleven**	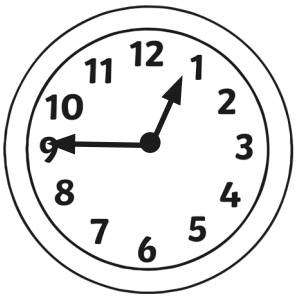 **quarter to one**	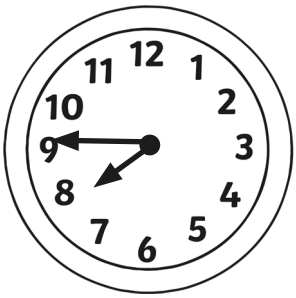 **quarter to eight**
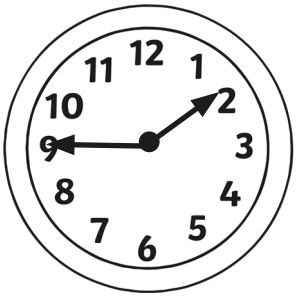 **quarter to two**	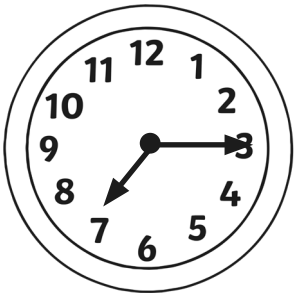 **quarter past seven**	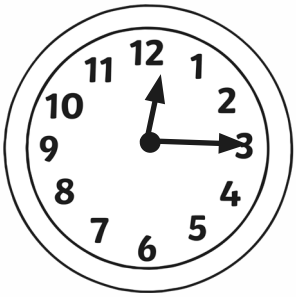 **quarter past twelve**